Cambridge International Examinations
Cambridge Pre-U Certificate

GEOGRAPHY (PRINCIPAL) **9768/01**

Paper 1 Geographical Issues **May/June 2015**

INSERT

2 hours 30 minutes

READ THESE INSTRUCTIONS FIRST

This Insert contains all the Figures referred to in the questions.

The syllabus is approved for use in England, Wales and Northern Ireland as a Cambridge International Level 3 Pre-U Certificate.

This document consists of **7** printed pages and **1** blank page.

DC (CW/JG) 98065/7
© UCLES 2015

CAMBRIDGE International Examinations

Fig. 1 for Question 1

The levels of risk from earthquakes

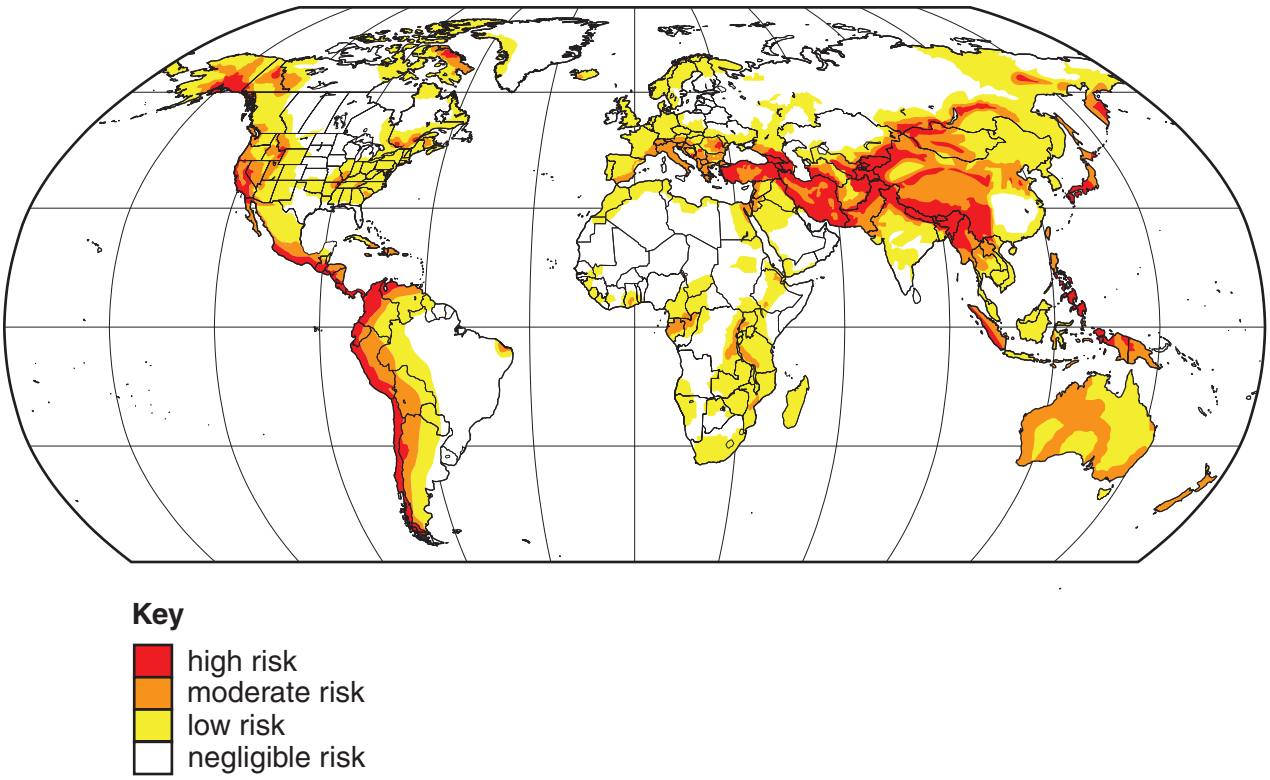

© UCLES 2015

Fig. 2A for Question 2

Current tracks and intensities of tropical cyclones (hurricanes) in the Caribbean and Atlantic Ocean

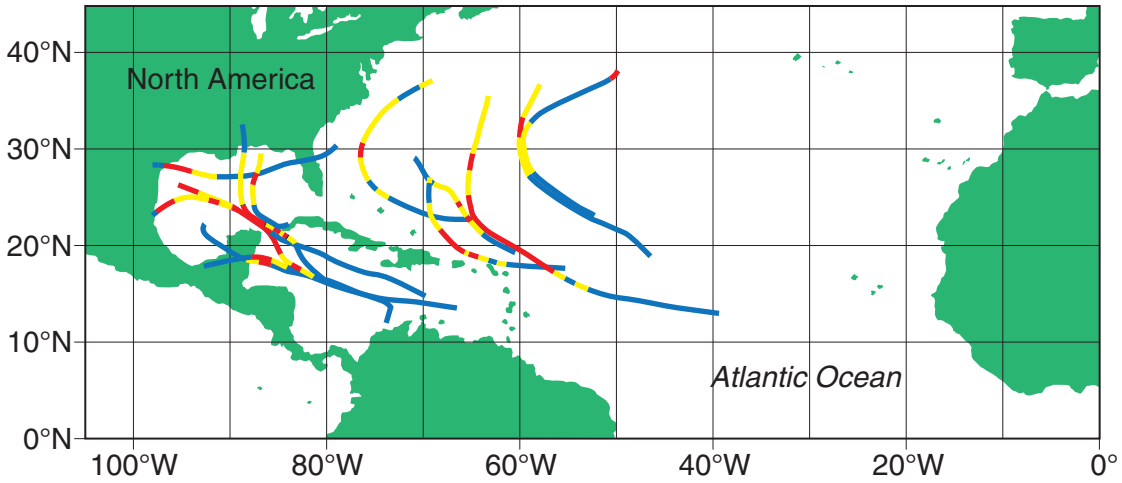

Fig. 2B for Question 2

Predicted tracks and intensities of tropical cyclones (hurricanes) in the future in the Caribbean and Atlantic Ocean as a result of climate change

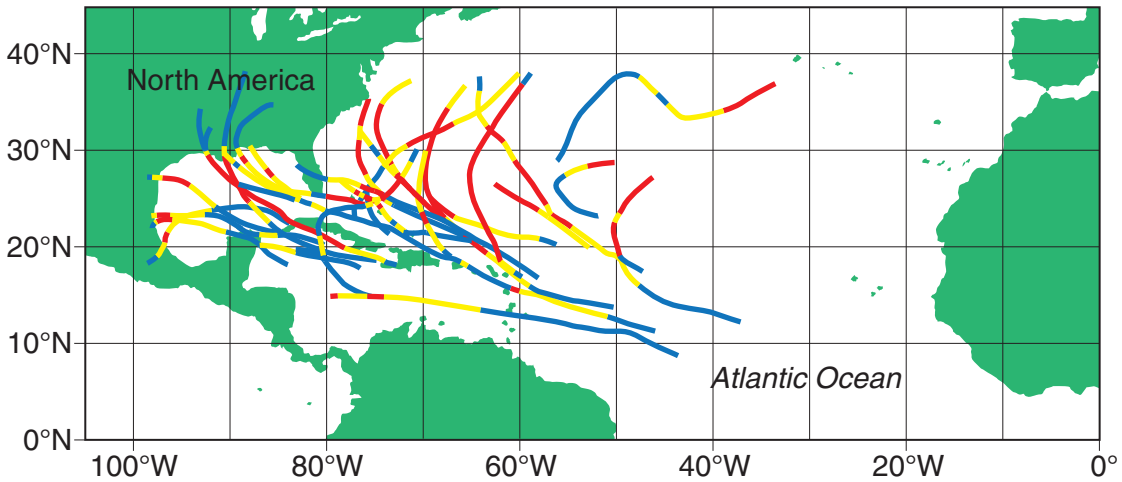

Key

Cyclone (hurricane) intensity

- category 4 - category 5
- category 3
- category 2

Fig. 3 for Question 3

The main components of the hydrological cycle

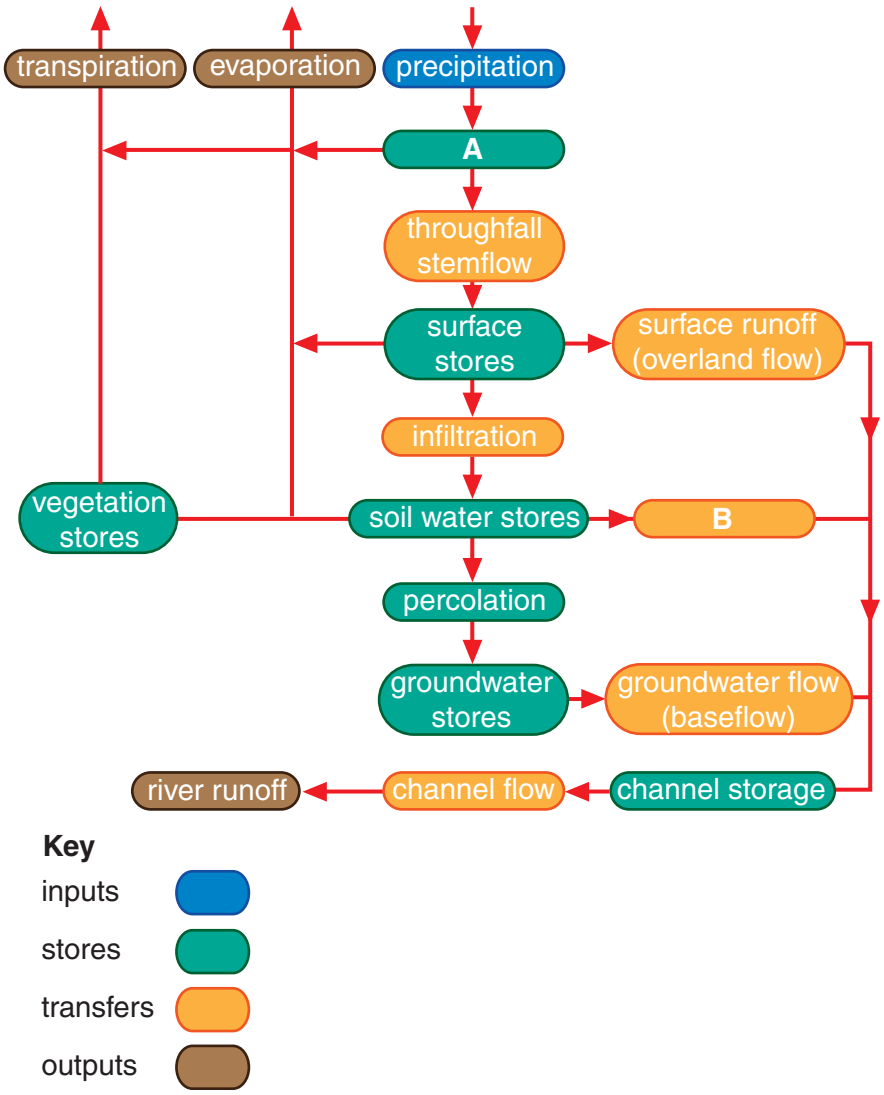

Fig. 4 for Question 3

The year with the highest water level 'above flood stage' of the River Mississippi at a number of points

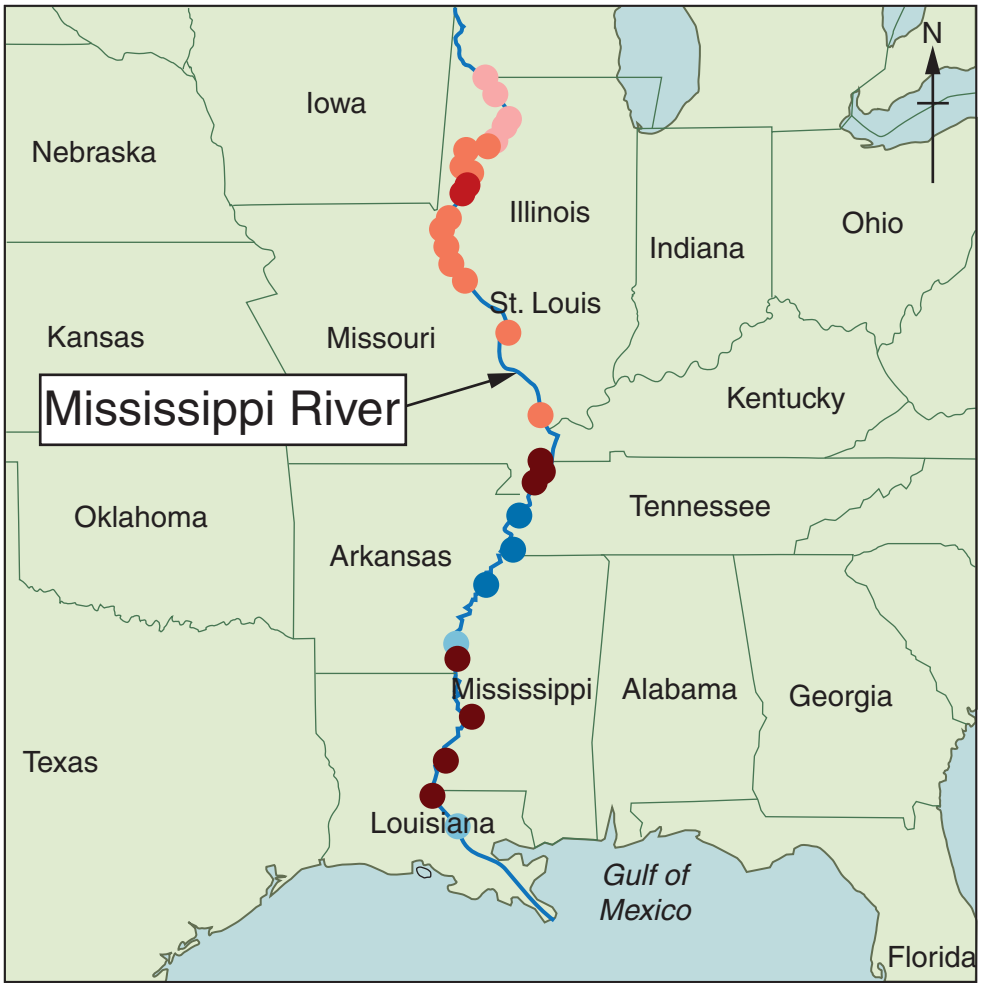

Key

Year with highest water level 'above flood stage' at each point

- 2011
- 2008
- 1993
- 1965
- 1937
- 1927

0 400 km

Fig. 5 for Question 4

Homicide (murder) rates per 100 000 people for 2011

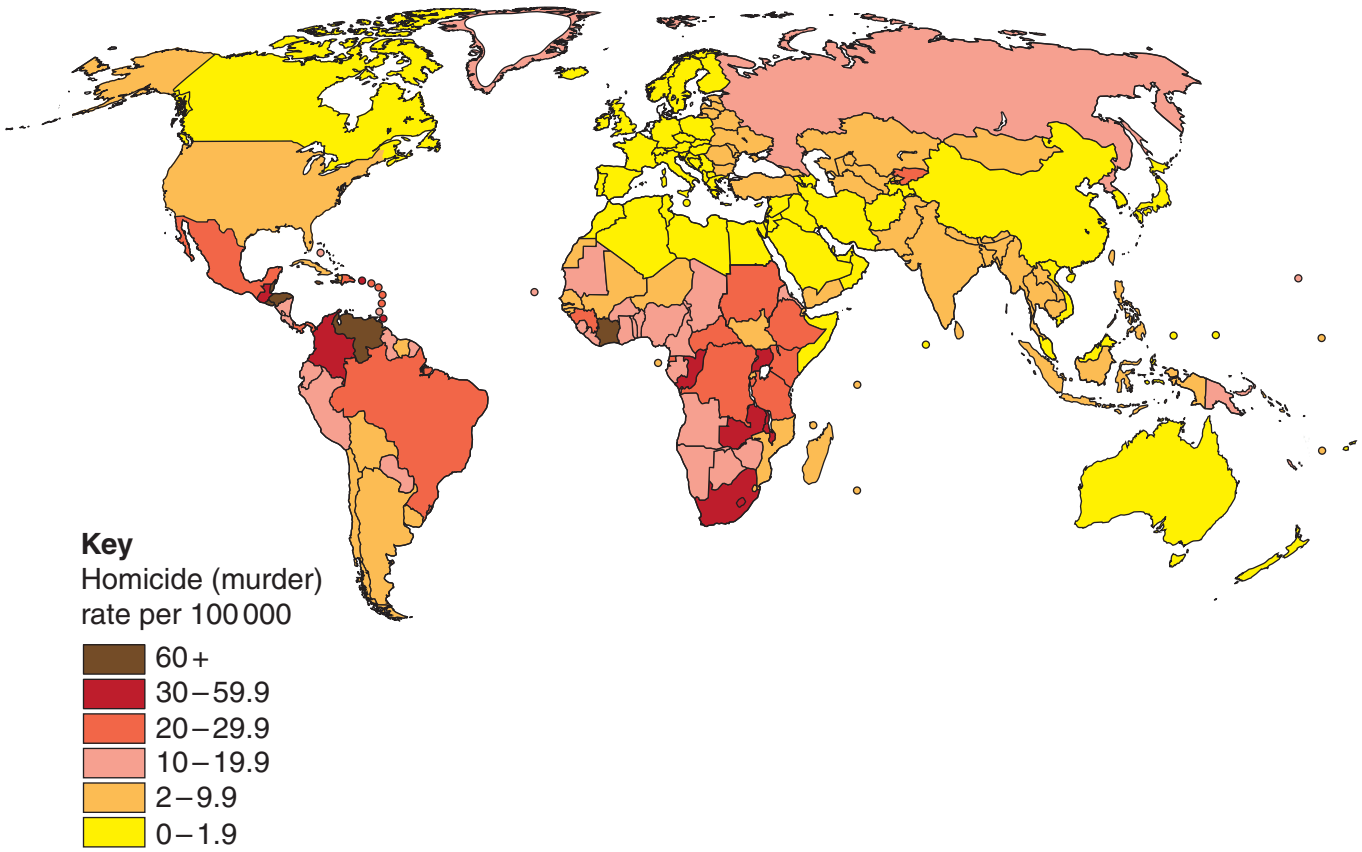

Fig. 6 for Question 5

Infant mortality rates for 1990 and 2012 for selected geographical regions

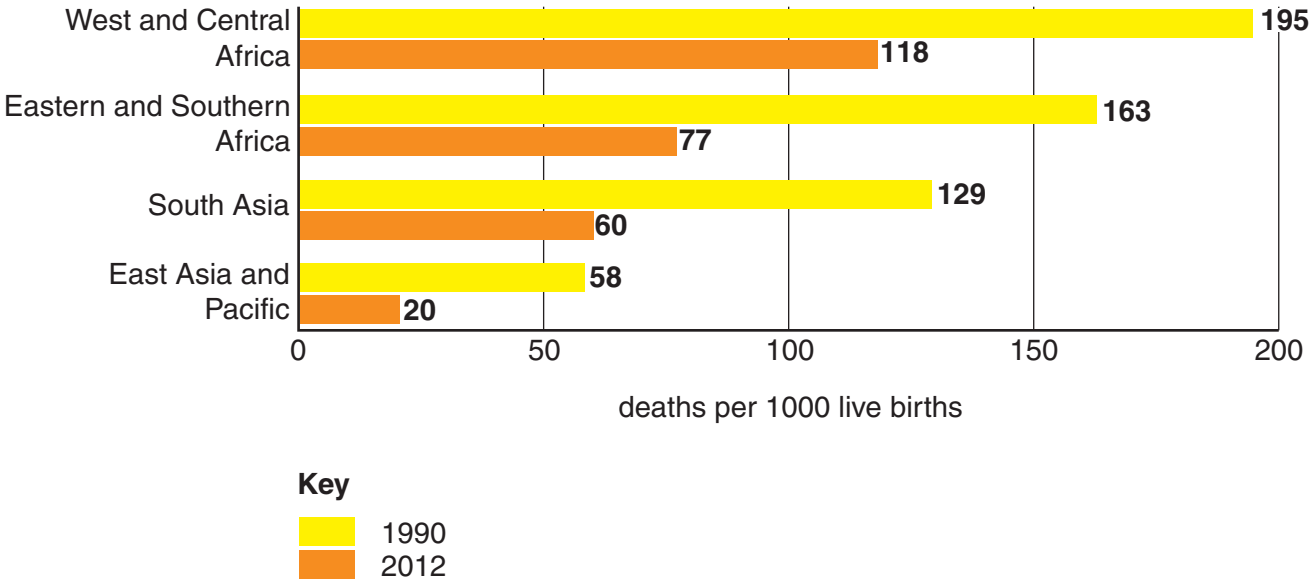

© UCLES 2015

Fig. 7 for Question 6

The share of national income of the top one per cent of earners for selected countries for the period 1980 – 2010

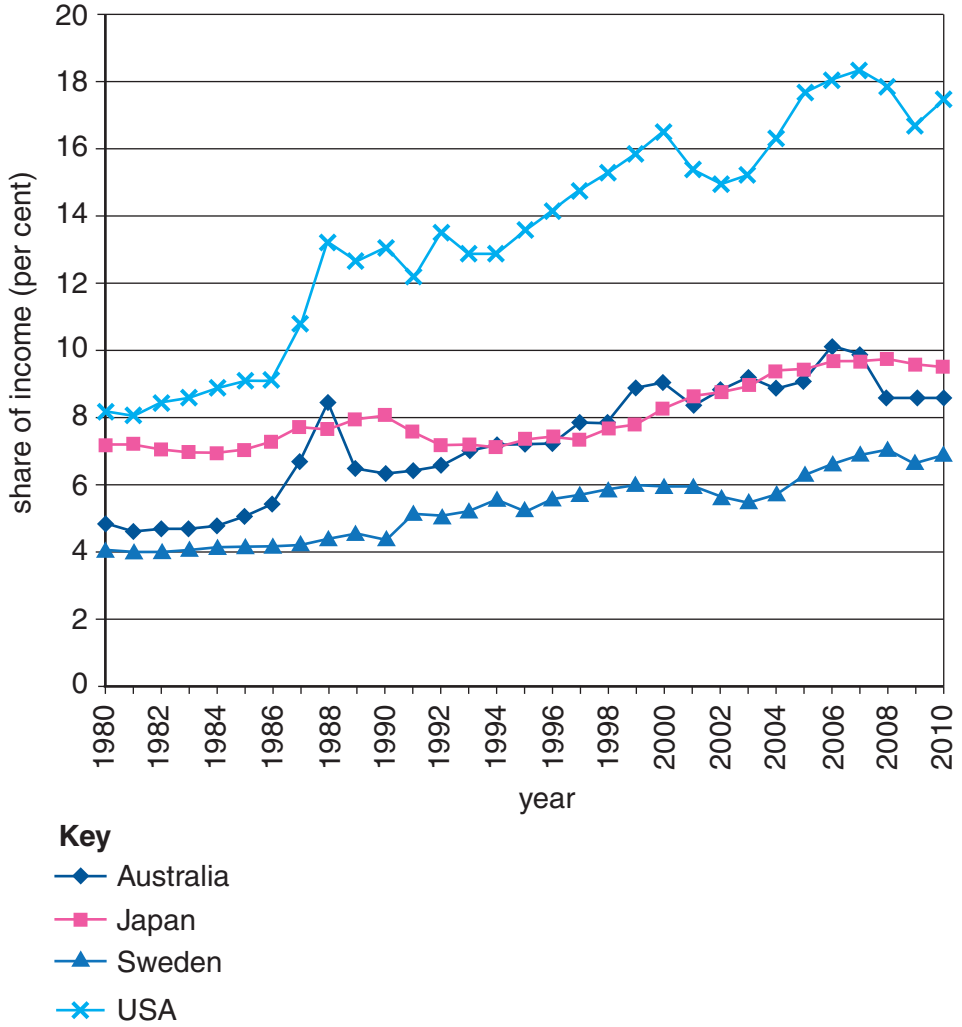

BLANK PAGE

Permission to reproduce items where third-party owned material protected by copyright is included has been sought and cleared where possible. Every reasonable effort has been made by the publisher (UCLES) to trace copyright holders, but if any items requiring clearance have unwittingly been included, the publisher will be pleased to make amends at the earliest possible opportunity.

To avoid the issue of disclosure of answer-related information to candidates, all copyright acknowledgements are reproduced online in the Cambridge International Examinations Copyright Acknowledgements Booklet. This is produced for each series of examinations and is freely available to download at www.cie.org.uk after the live examination series.

Cambridge International Examinations is part of the Cambridge Assessment Group. Cambridge Assessment is the brand name of University of Cambridge Local Examinations Syndicate (UCLES), which is itself a department of the University of Cambridge.

© UCLES 2015